Math 9 - Equations for Visual Patterns Assignment

On a separate paper, sketch the ① next pattern, give the ② table of values, ③ description in words, and an ④ equation that describes the pattern, and the output when $i = 10$.

(D)

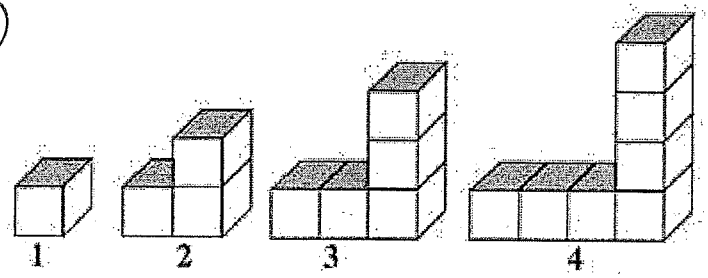

(E)

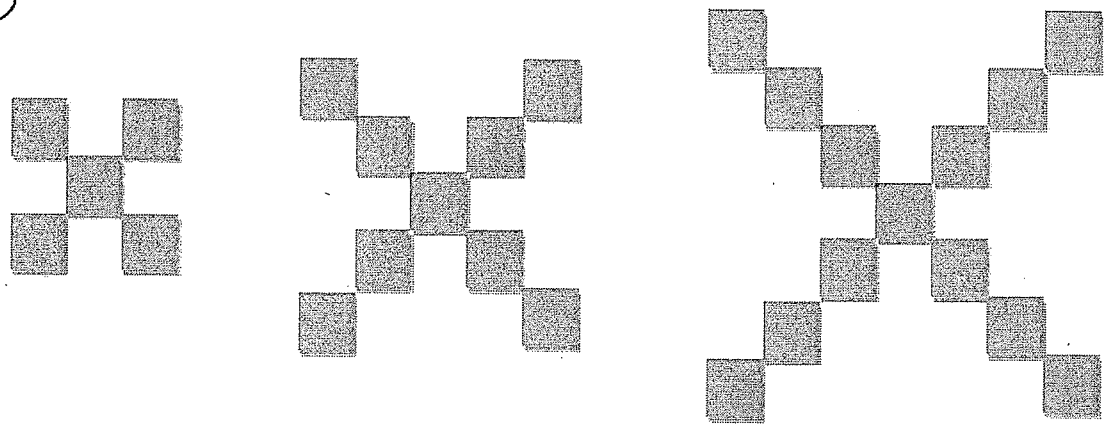

(F)

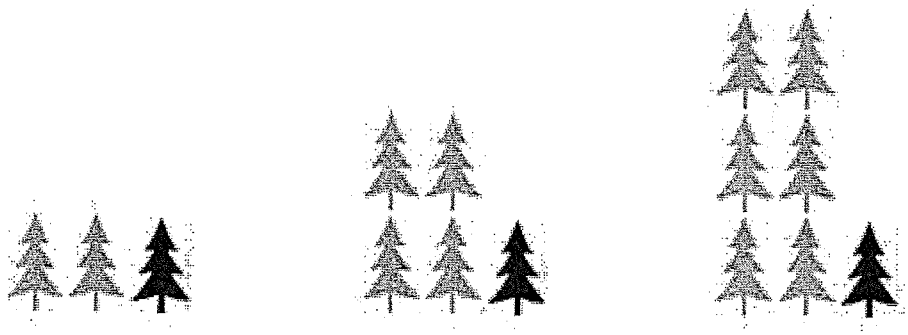

(G)

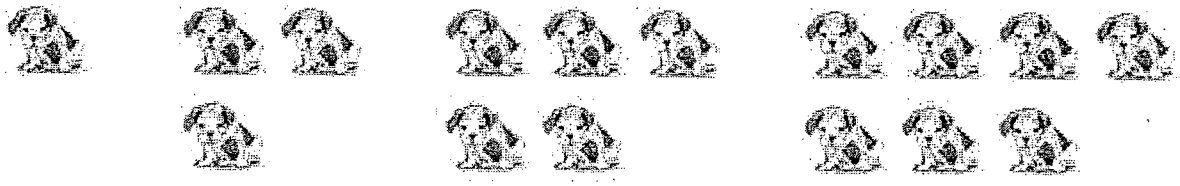

(H)

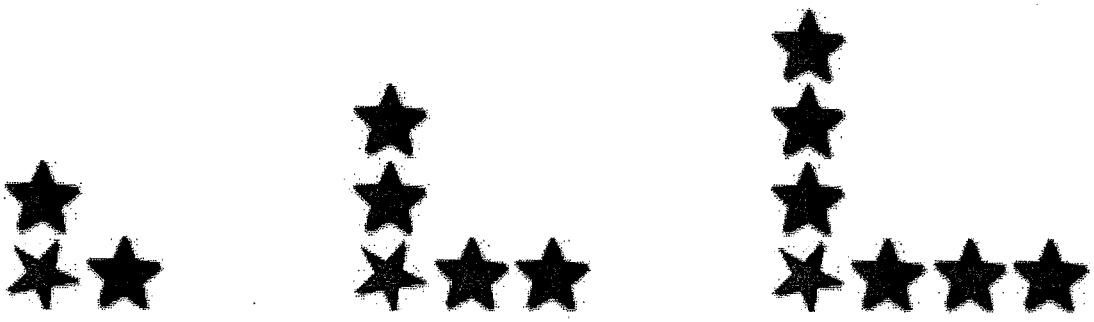

(I)

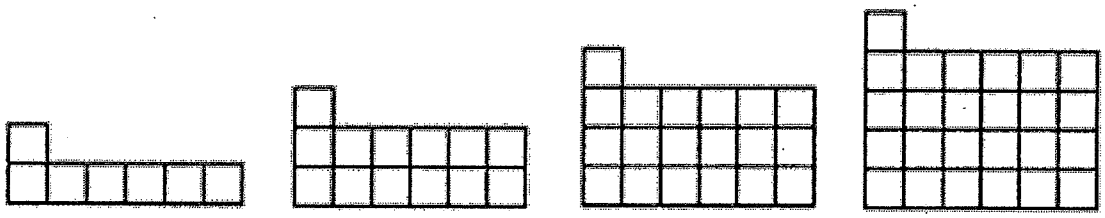

(J)

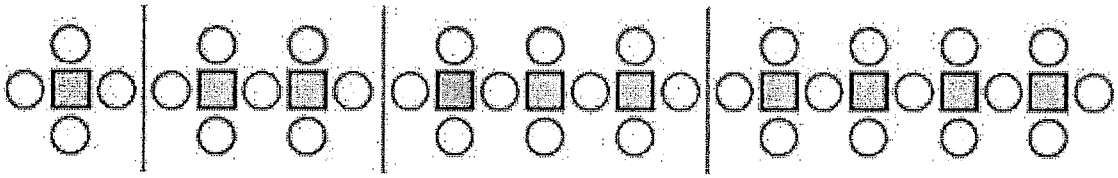

(K)

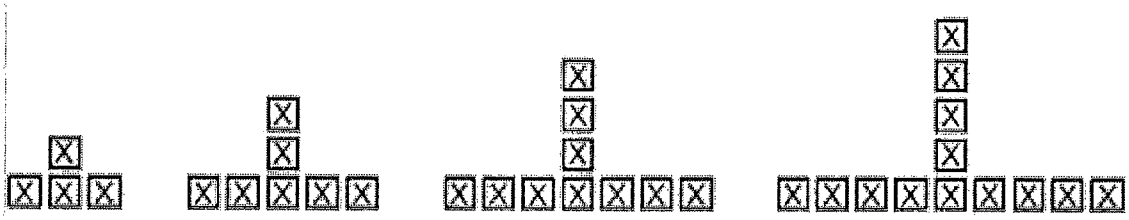

(L)

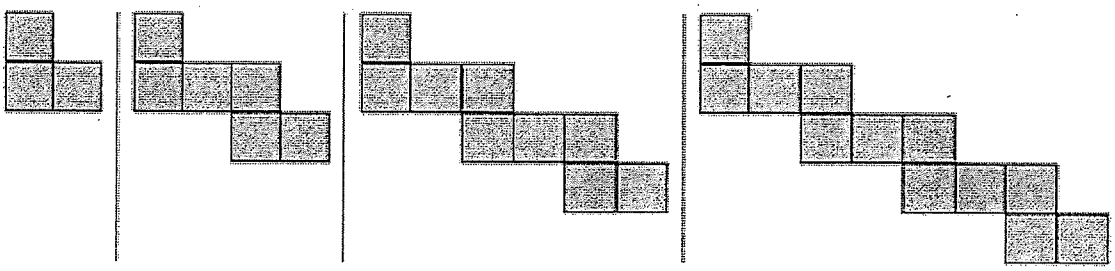